Blood Loss Estimation Worksheet

Name:_____Date:_____

Station	Estimate
Station 1	Place the estimated ml of each pad A_____ B_____ C_____ D_____
Station 2	Place the estimated ml of each cloth A_____ B_____ C_____ D_____
Station 3	Place the estimated ml of each chux pad A_____ B_____ C_____ D_____

1 Cup = 250 mL
= 5 cm clot (small orange size)

TEACH

Station 1

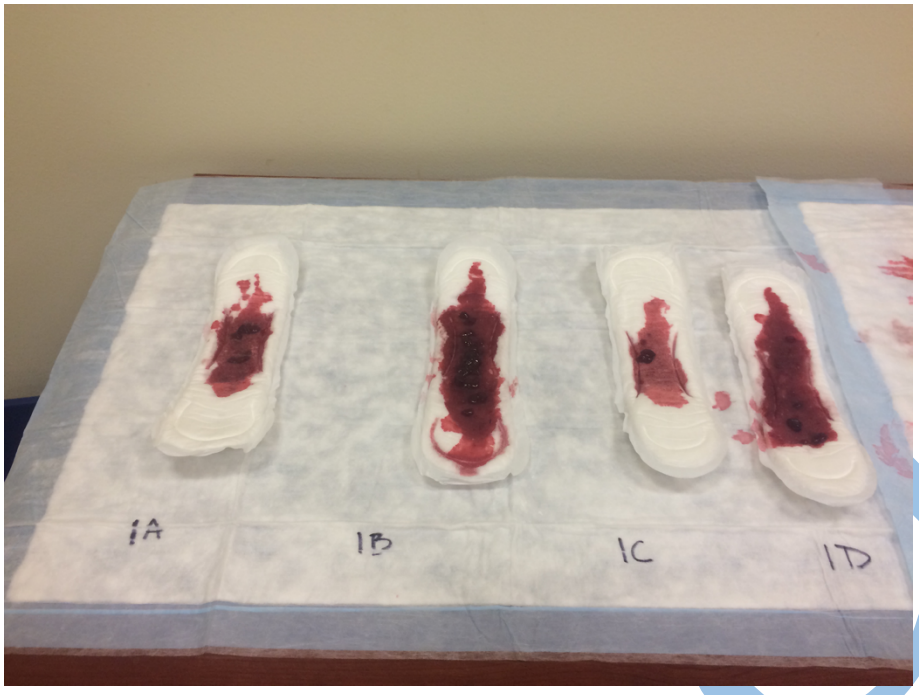

Station 2

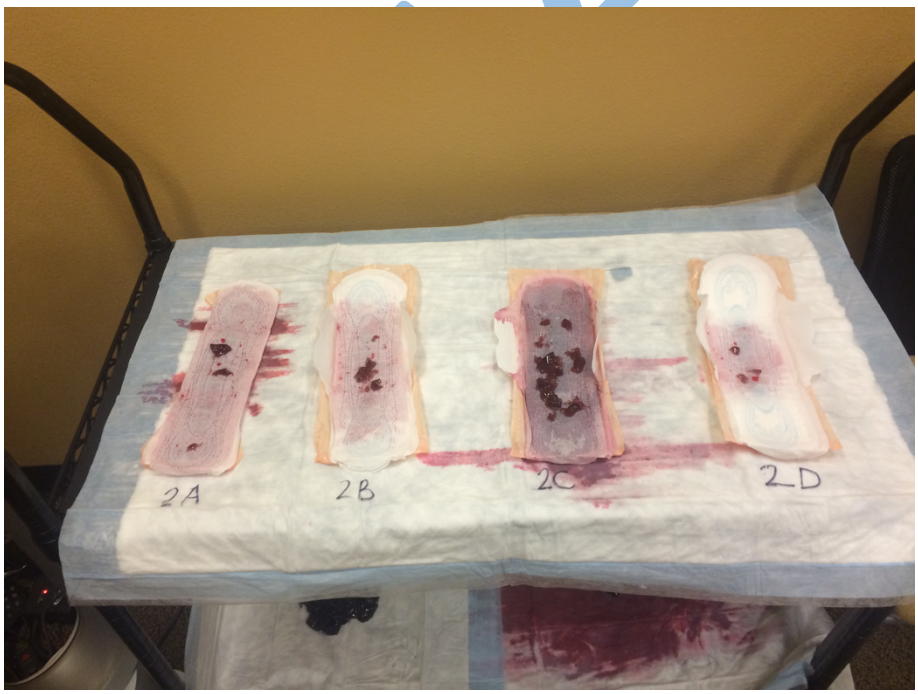

Station 3A-3B

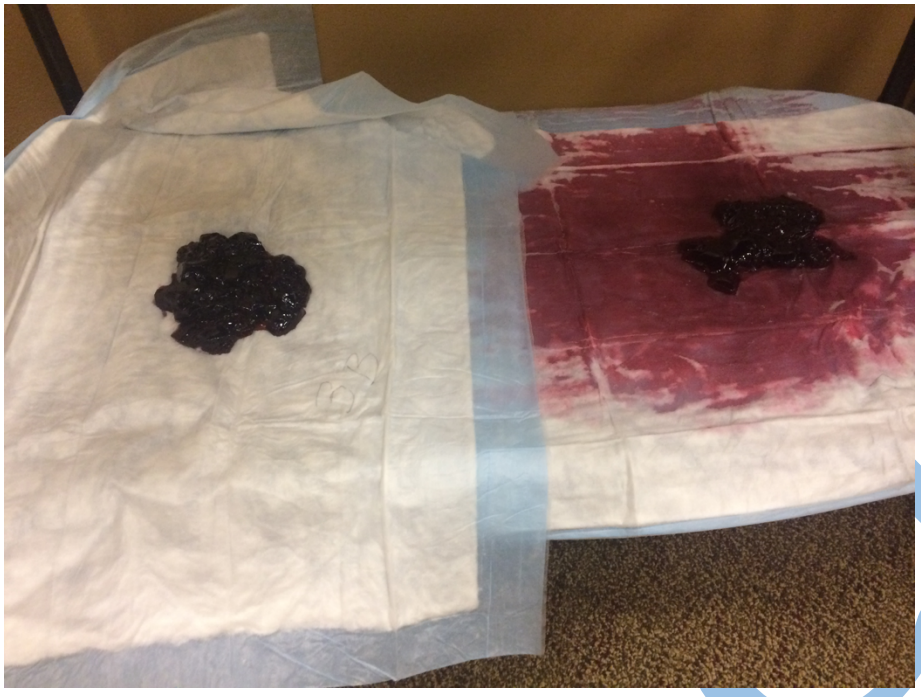

Station 3C

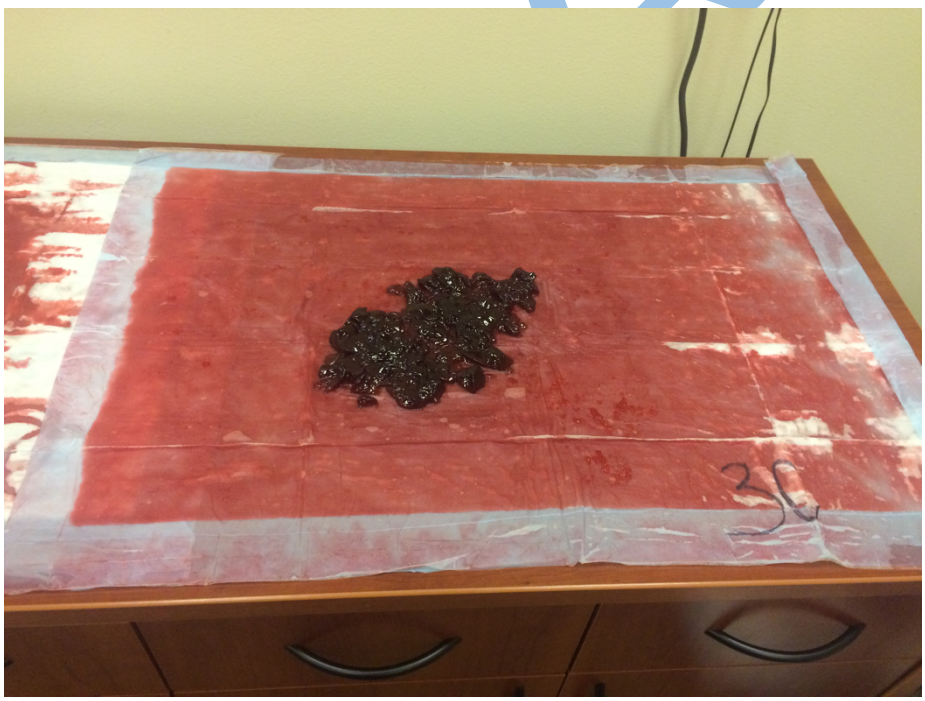

Station 3D

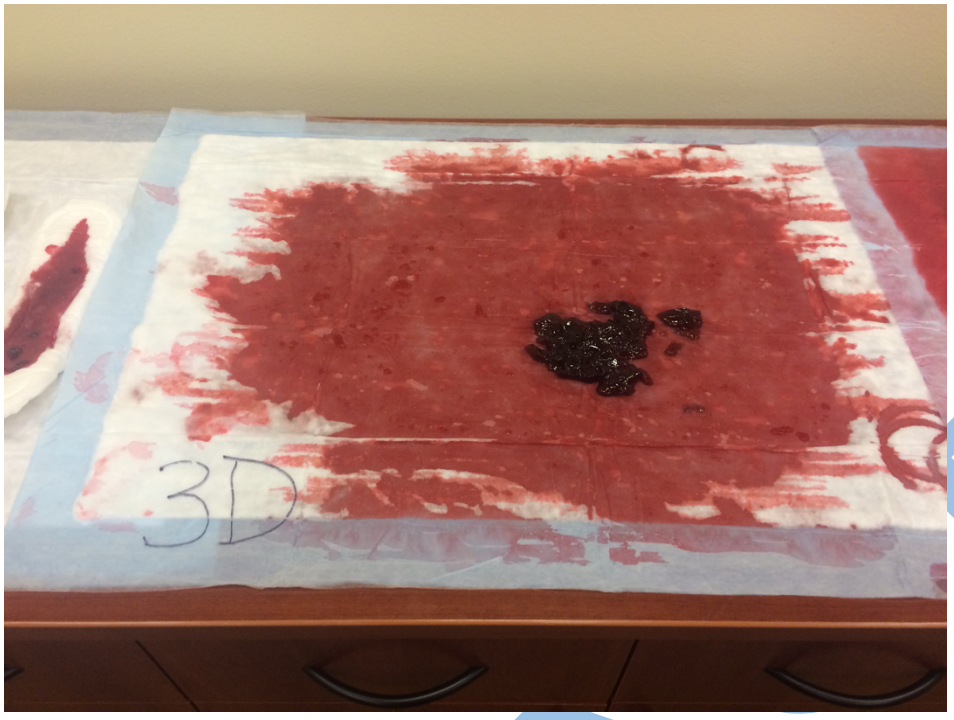

TEACH

We would like acknowledge the University of Chicago for presenting the EBL at NAF in Spring, 2015